Name: _____ Date: _____

How many?

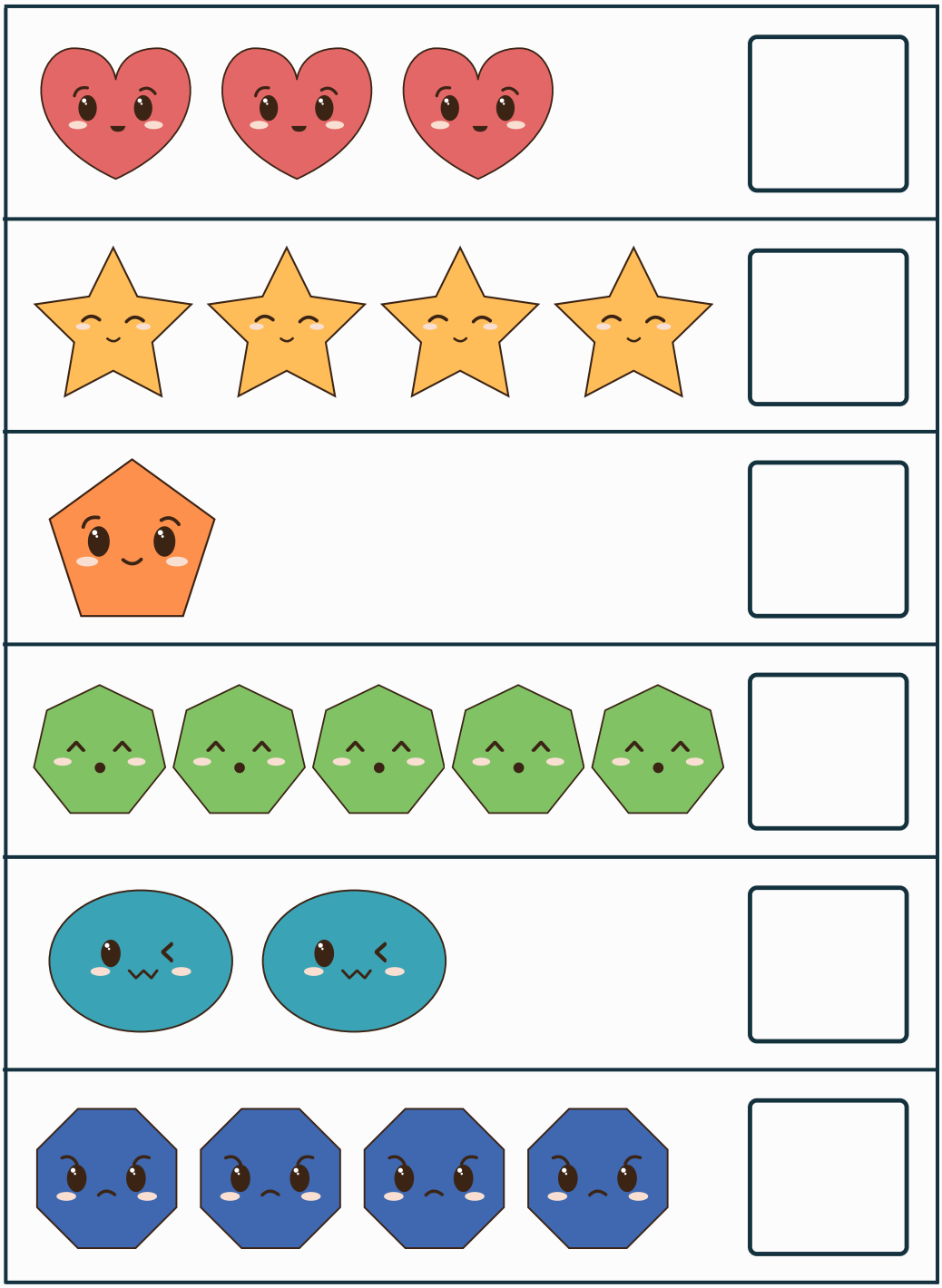

Count the 2D shapes and write the numbers (1-10) in the boxes.

Go to coloringonly.com
for free coloring pages, printables, and other learning resources for kids. © 2023 coloring only

Coloring Only