Name: ..... **Date:** .....

Find The Area In Square

Find the area of the following rectangles (Formula = L× B)

1.

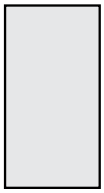

2.

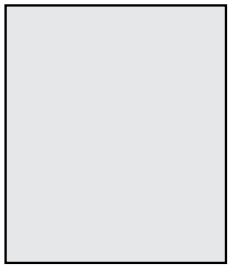

3.

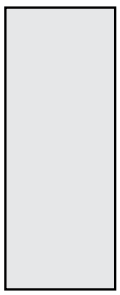

4.

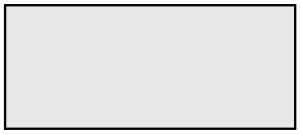

5.

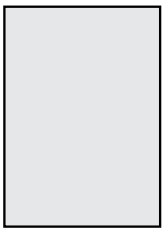

6.

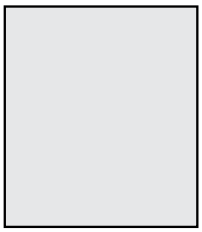

7.

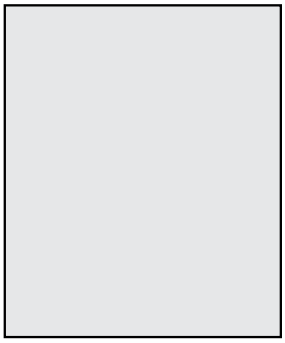

8.

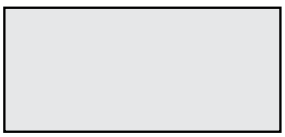

Coloring Only

Visit coloringonly.com for free coloring pages, printables, educational games, and other learning resources for kids.

© 2024 Coloring Only