Name: ..... Date: .....

M: General math - Brain teaser

Come on children, let us do some mixed calculations now and enjoy this brain teaser. Find out the values of given objects.

1 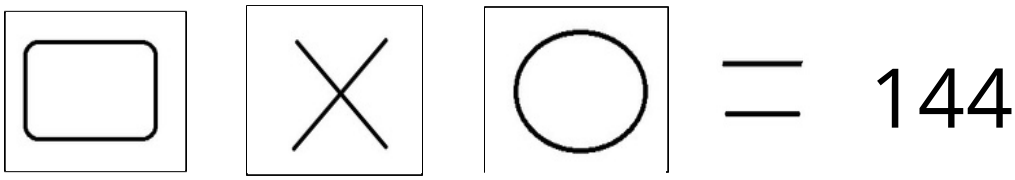

2 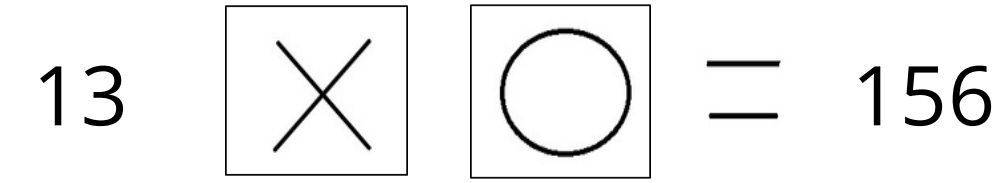

3 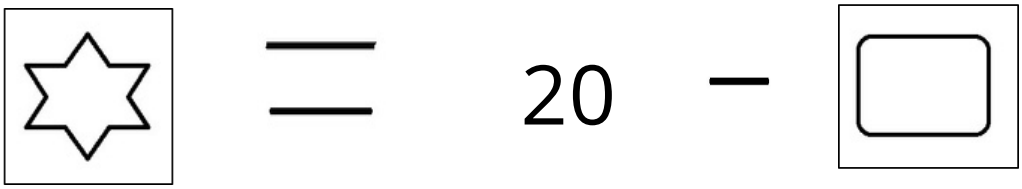

4 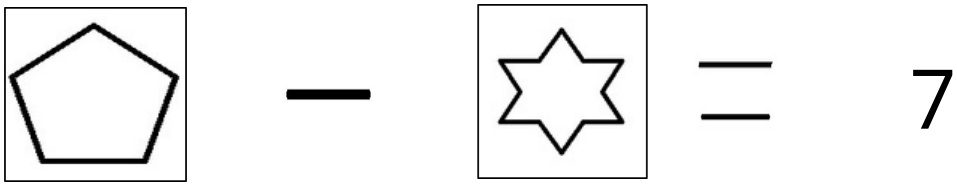

5 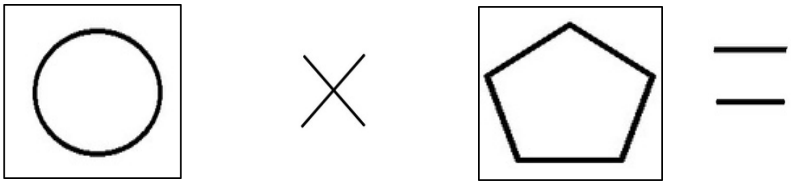

Answer Key: 1. 12 * 12 = 144 2. 13 * 12 = 156 3. 8 = 20 - 12 4. 15 - 8 = 7 5. 12 * 15 = 180

Coloring Only

Visit coloringonly.com for free coloring pages, printables, educational games, and other learning resources for kids.

© 2024 Coloring Only