Name: ..... **Date:** .....

NUMBER PYRAMID

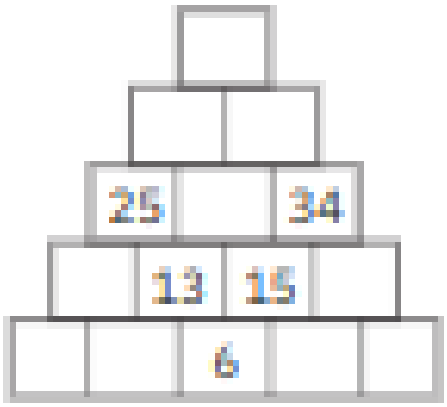

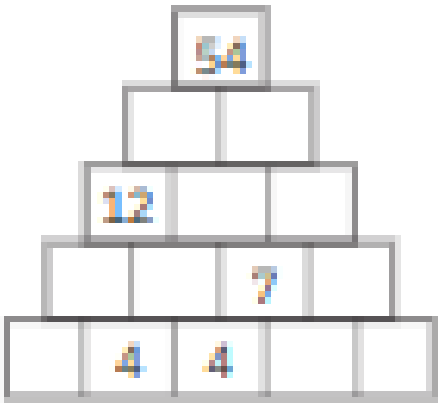

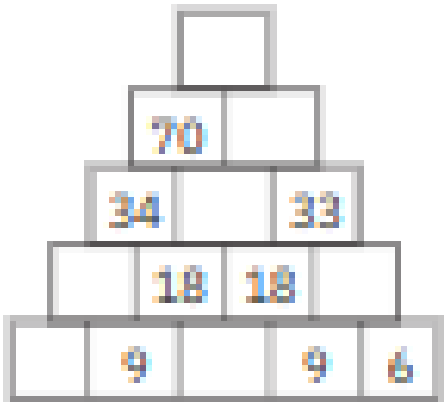

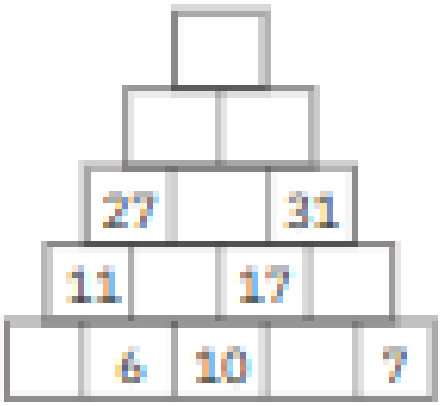

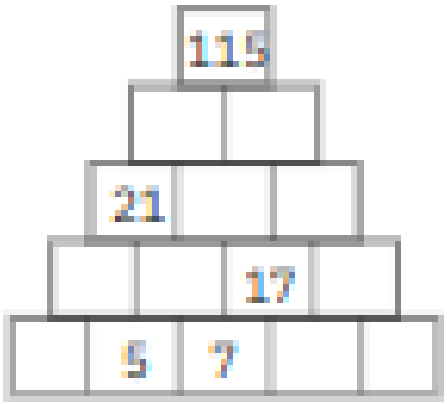

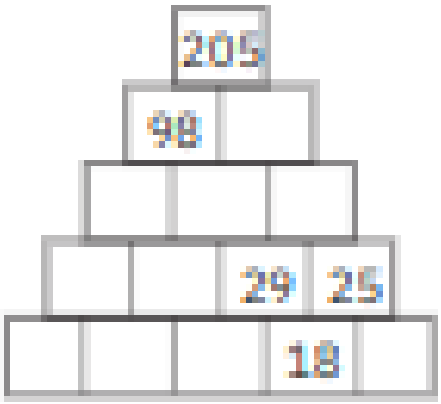

For each of these number pyramids, the value of each cell is the sum of the two bottom cells. Can you fill the missing values in each pyramid.

Coloring Only

Visit coloringonly.com for free coloring pages, printables, educational games, and other learning resources for kids.

© 2024 Coloring Only