Name: .....

Date: .....

Answer It

Look at the grid and answer the following question. One example is given below.

Titbits: '9' is a magic number as when you multiply a number by '9' and add the digits of the number together, its sum will always be 9.

Which box is the bird in?

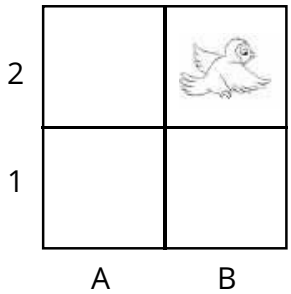

Ans = B2

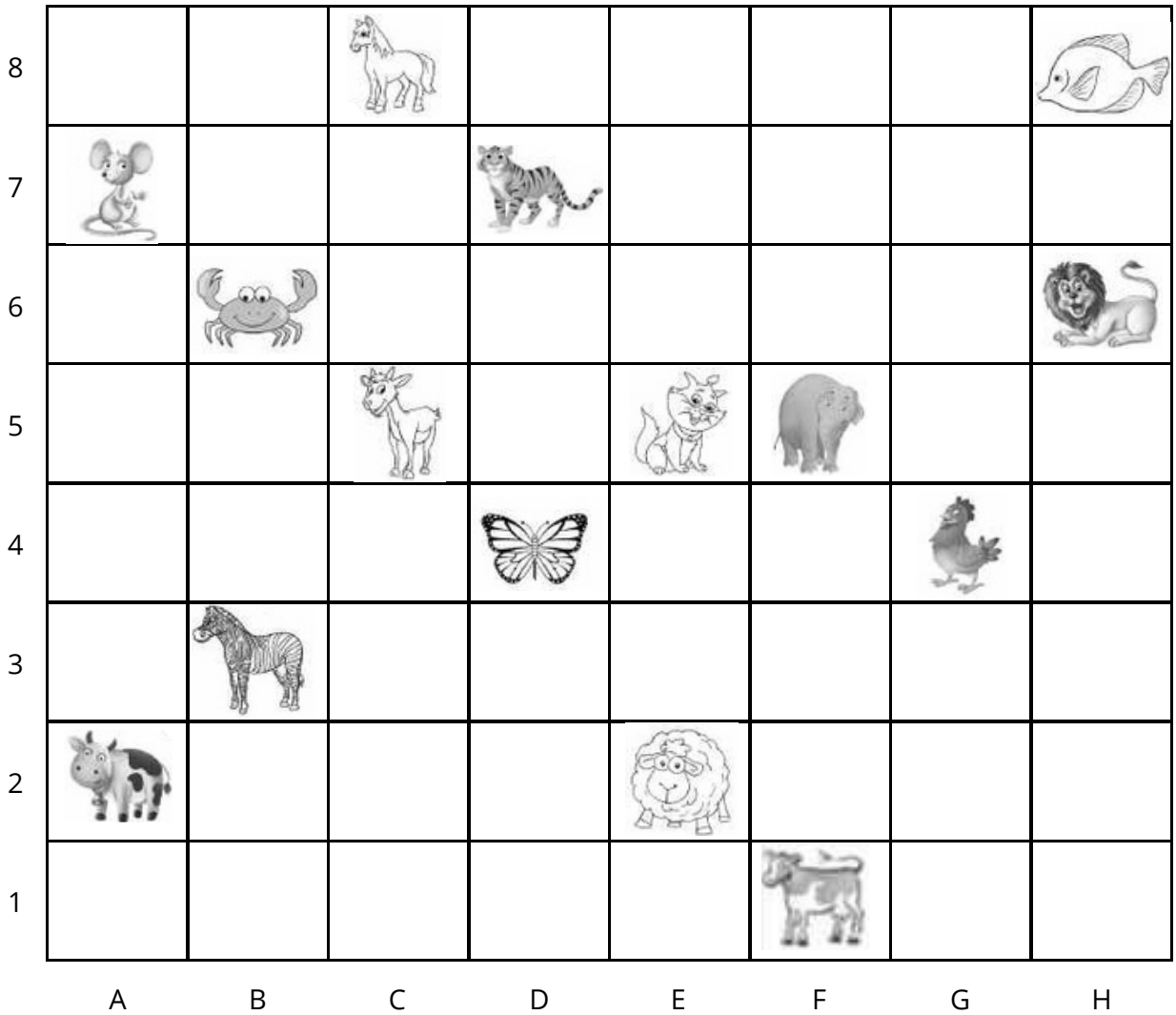

Coloring Only

Visit coloringonly.com for free coloring pages, printables, educational games, and other learning resources for kids.

© 2024 Coloring Only