Name: ..... **Date:** .....

Geometry And Shapes: Sorting

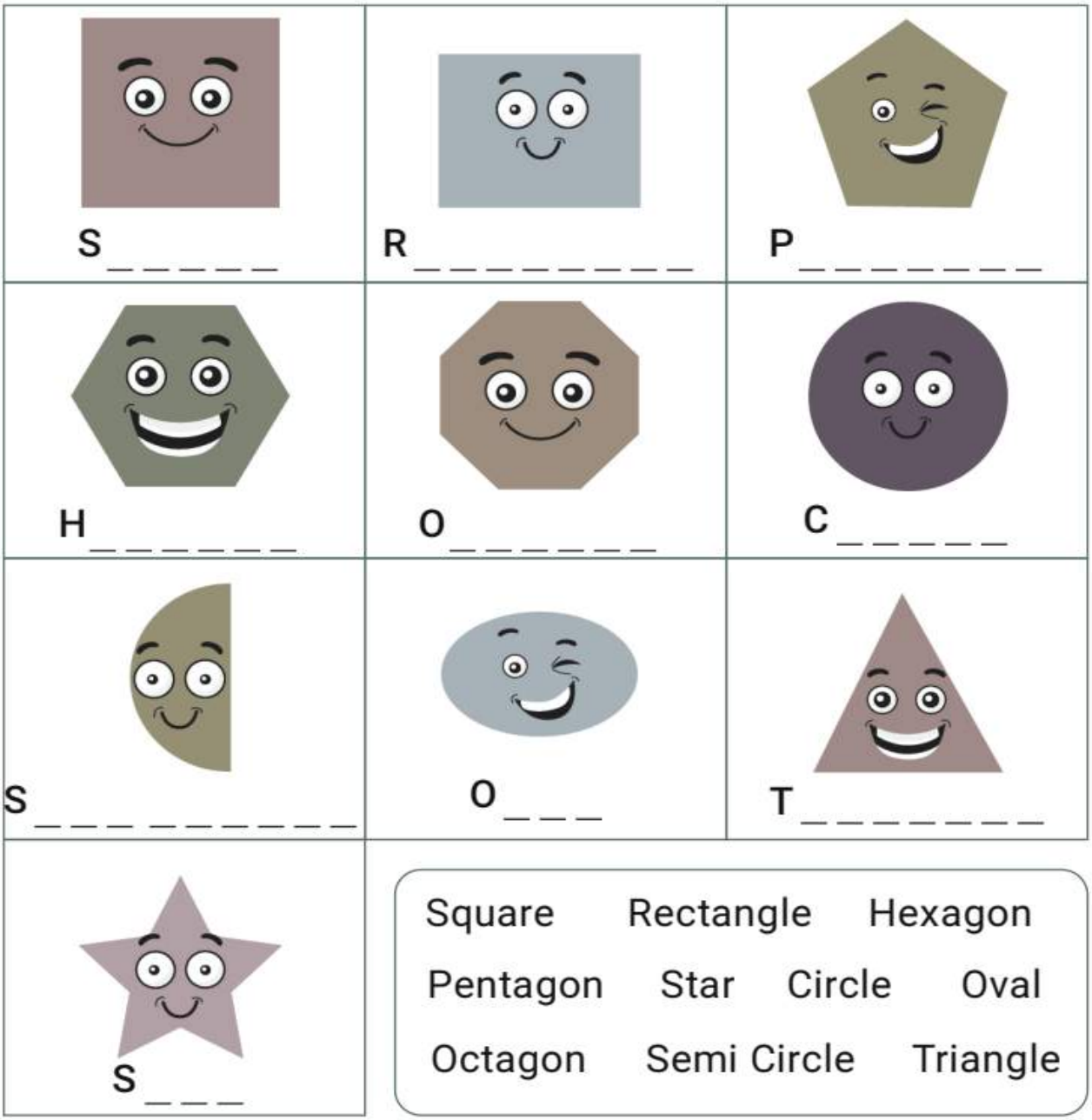

Find the correct name of the shape from the key words given below and write the names of the shapes.

Coloring Only

Visit coloringonly.com for free coloring pages, printables, educational games, and other learning resources for kids.
© 2024 Coloring Only