Name: ..... **Date:** .....

Patterns: Identify Patterns

Fill in the blanks to describe the number pattern given below. One example has been done for you.

1.	2							16

Count Up by 2 form 2 to 16 .

2.	5							

Count _____ by _____ form _____ to _____

3.	44			32		24	20	

Count _____ by _____ form _____ to _____

4.	100	90			60	50		30

Count _____ by _____ form _____ to _____

5.	9	12		18		24	27	

Count _____ by _____ form _____ to _____

6.	48	46		42		38		34

Count _____ by _____ form _____ to _____

Coloring Only

Visit coloringonly.com for free coloring pages, printables, educational games, and other learning resources for kids.
© 2024 Coloring Only