Name: .....

Date: .....

Time: Observation

Write the correct time.

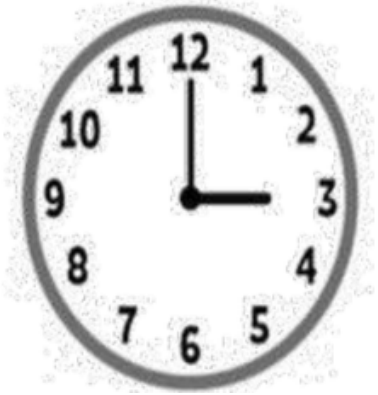

_____O' Clock

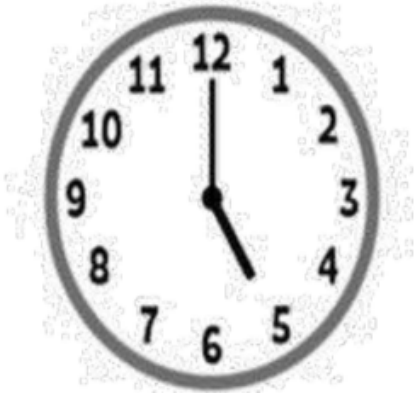

_____O' Clock

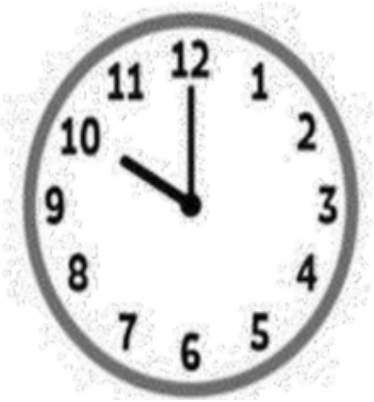

_____O' Clock

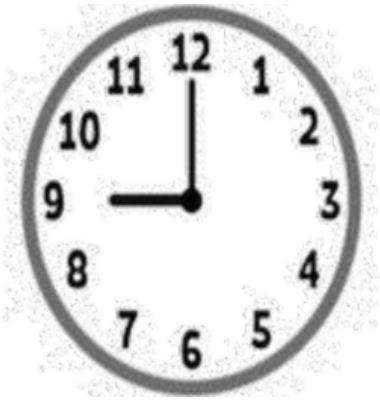

_____O' Clock

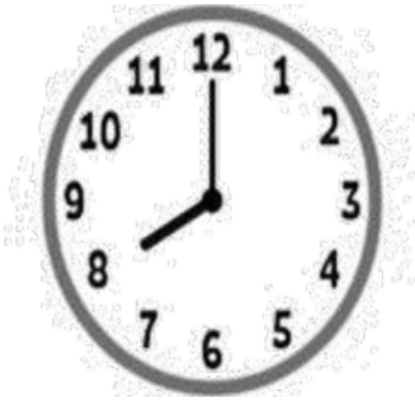

_____O' Clock

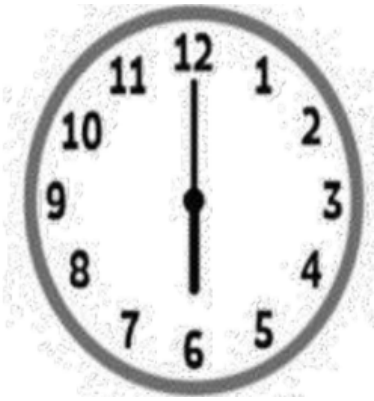

_____O' Clock

Coloring Only

Visit coloringonly.com for free coloring pages, printables, educational games, and other learning resources for kids.

© 2024 Coloring Only