Name: .....

Date: .....

Shapes: Count The Shapes

Count the shapes in each box and circle the correct number in the box given below.

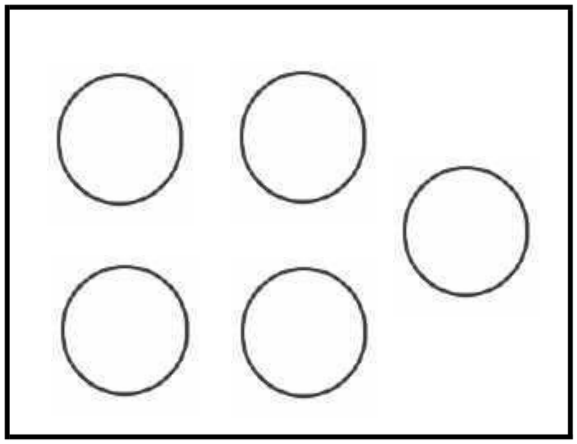

2	4	5

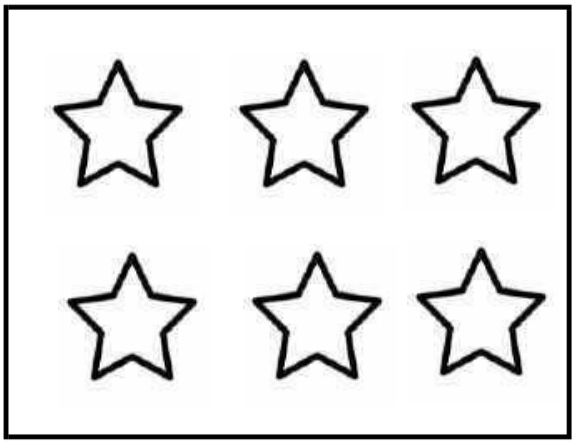

6	5	4

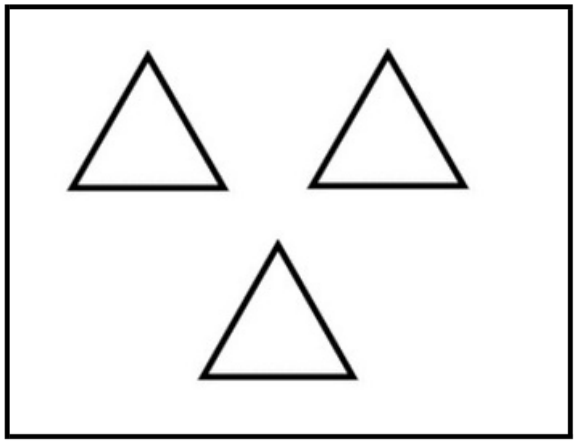

2	3	5

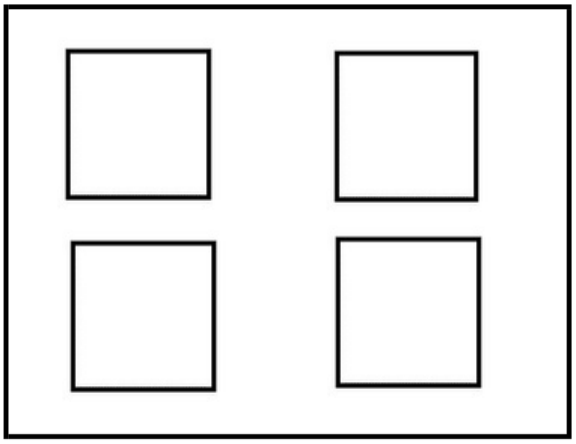

6	5	4

Coloring Only

Visit coloringonly.com for free coloring pages, printables, educational games, and other learning resources for kids.

© 2024 Coloring Only