Name: ..... **Date:** .....

Write more, less or equal to fill the blank spaces below.

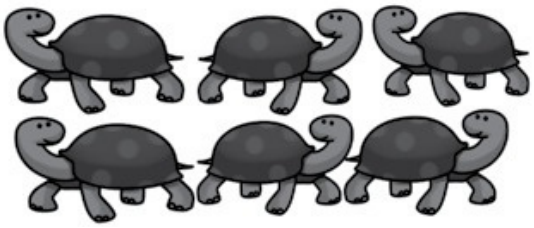

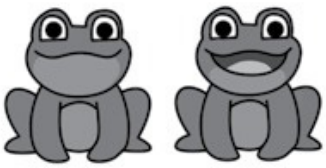

6 is _____ than 2

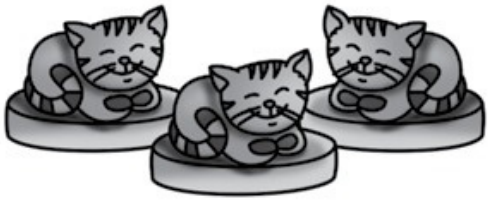

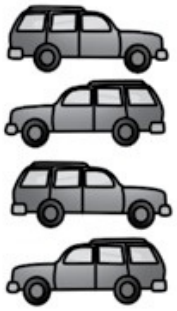

3 is _____ than 4

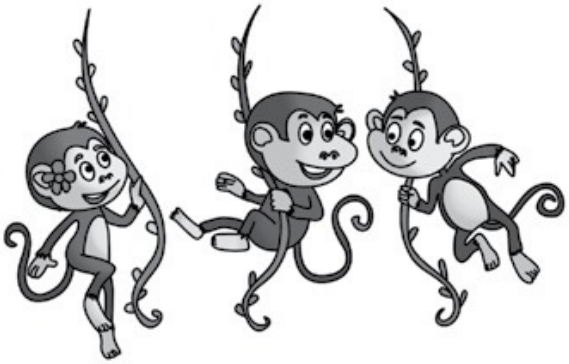

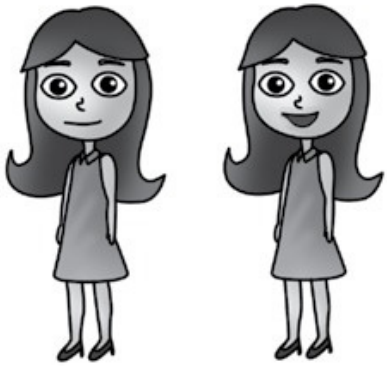

3 is _____ than 2

Coloring Only

Visit coloringonly.com for free coloring pages, printables, educational games, and other learning resources for kids.

© 2024 Coloring Only